Fatigue

David Roylance
Department of Materials Science and Engineering
Massachusetts Institute of Technology
Cambridge, MA 02139

May 1, 2001

Introduction

The concept of "fatigue" arose several times in the Module on Fracture (Module 23), as in the growth of cracks in the Comet aircraft that led to disaster when they became large enough to propagate catastrophically as predicted by the Griffith criterion. Fatigue, as understood by materials technologists, is a process in which damage accumulates due to the repetitive application of loads that may be well below the yield point. The process is dangerous because a single application of the load would not produce any ill effects, and a conventional stress analysis might lead to a assumption of safety that does not exist.

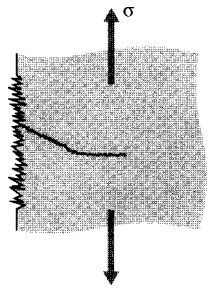

Figure 1: Intrusion-extrusion model of fatigue crack initiation.

In one popular view of fatigue in metals, the fatigue process is thought to begin at an internal or surface flaw where the stresses are concentrated, and consists initially of shear flow along slip planes. Over a number of cycles, this slip generates intrusions and extrusions that begin to resemble a crack. A true crack running inward from an intrusion region may propagate initially along one of the original slip planes, but eventually turns to propagate transversely to the principal normal stress as seen in Fig. 1.

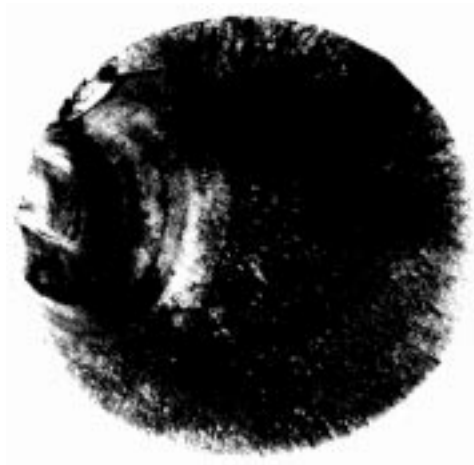

Figure 2: Typical fatigue-failure surfaces. From B. Chalmers, *Physical Metallurgy,* Wiley, p. 212, 1959.

When the failure surface of a fatigued specimen is examined, a region of slow crack growth is usually evident in the form of a "clamshell" concentric around the location of the initial flaw. (See Fig. 2.) The clamshell region often contains concentric "beach marks" at which the crack was arrested for some number of cycles before resuming its growth. Eventually, the crack may become large enough to satisfy the energy or stress intensity criteria for rapid propagation, following the previous expressions for fracture mechanics. This final phase produces the rough surface typical of fast fracture. In postmortem examination of failed parts, it is often possible to

correlate the beach marks with specific instances of overstress, and to estimate the applied stress at failure from the size of the crack just before rapid propagation and the fracture toughness of the material.

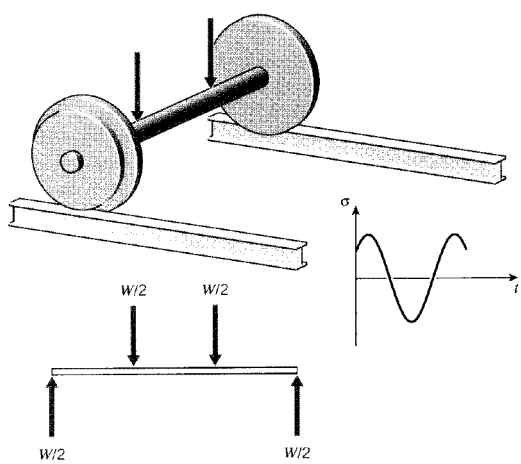

Figure 3: Fatigue in a railcar axle.

The modern study of fatigue is generally dated from the work of A. Wöhler, a technologist in the German railroad system in the mid-nineteenth century. Wohler was concerned by the failure of axles after various times in service, at loads considerably less than expected. A railcar axle is essentially a round beam in four-point bending, which produces a compressive stress along the top surface and a tensile stress along the bottom (see Fig. 3). After the axle has rotated a half turn, the bottom becomes the top and vice versa, so the stresses on a particular region of material at the surface varies sinusoidally from tension to compression and back again. This is now known as *fully reversed* fatigue loading.

S-N curves

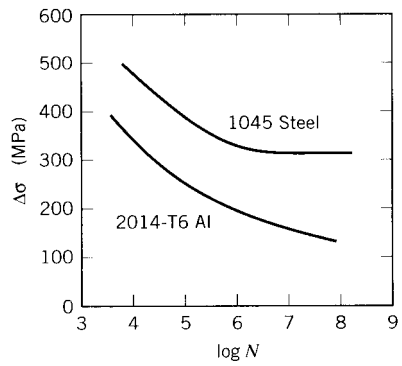

Figure 4: $S - N$ curves for aluminum and low-carbon steel.

Well before a microstructural understanding of fatigue processes was developed, engineers had developed empirical means of quantifying the fatigue process and designing against it. Perhaps the most important concept is the *S-N diagram,* such as those shown in Fig. 4[1], in which a constant cyclic stress amplitude S is applied to a specimen and the number of loading cycles N until the specimen fails is determined. Millions of cycles might be required to cause failure at lower loading levels, so the abscissa in usually plotted logarithmically.

In some materials, notably ferrous alloys, the $S - N$ curve flattens out eventually, so that below a certain *endurance limit* σ_e failure does not occur no matter how long the loads are cycled. Obviously, the designer will size the structure to keep the stresses below σ_e by a suitable safety factor if cyclic loads are to be withstood. For some other materials such as aluminum, no endurance limit exists and the designer must arrange for the planned lifetime of the structure to be less than the failure point on the $S - N$ curve.

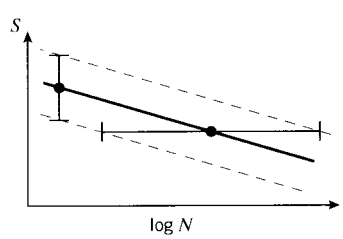

Figure 5: Variability in fatigue lifetimes and fracture strengths.

Statistical variability is troublesome in fatigue testing; it is necessary to measure the lifetimes of perhaps twenty specimens at each of ten or so load levels to define the $S - N$ curve with statistical confidence[2]. It is generally impossible to cycle the specimen at more than approximately 10Hz (inertia in components of the testing machine and heating of the specimen often become problematic at higher speeds) and at that speed it takes 11.6 days to reach 10^7 cycles of loading. Obtaining a full $S - N$ curve is obviously a tedious and expensive procedure.

[1] H.W. Hayden, W.G. Moffatt, and J. Wulff, *The Structure and Properties of Materials,* Vol. III, John Wiley & Sons, 1965.

[2] *A Guide for Fatigue Testing and the Statistical Analysis of Fatigue Data,* ASTM STP-91-A, 1963.

At first glance, the scatter in measured lifetimes seems enormous, especially given the logarithmic scale of the abscissa. If the coefficient of variability in conventional tensile testing is usually only a few percent, why do the fatigue lifetimes vary over orders of magnitude? It must be remembered that in tensile testing, we are measuring the variability in stress at a given number of *cycles* (one), while in fatigue we are measuring the variability in cycles at a given *stress*. Stated differently, in tensile testing we are generating vertical scatter bars, but in fatigue they are horizontal (see Fig. 5). Note that we must expect more variability in the lifetimes as the $S-N$ curve becomes f atter, so that materials that are less prone to fatigue damage require more specimens to provide a given confidence limit on lifetime.

Effect of mean load

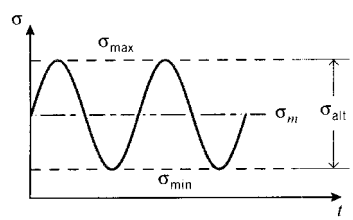

Figure 6: Simultaneous mean and cyclic loading.

Of course, not all actual loading applications involve fully reversed stress cycling. A more general sort of fatigue testing adds a *mean stress* σ_m on which a sinusoidal cycle is superimposed, as shown in Fig. 6. Such a cycle can be phrased in several ways, a common one being to state the alternating stress σ_{alt} and the *stress ratio* $R = \sigma_{min}/\sigma_{max}$. For fully reversed loading, $R = -1$. A stress cycle of $R = 0.1$ is often used in aircraft component testing, and corresponds to a tension-tension cycle in which $\sigma_{min} = 0.1\sigma_{max}$.

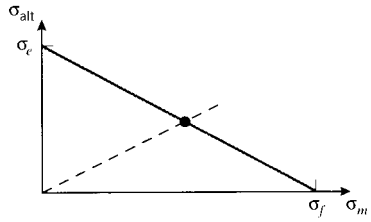

Figure 7: The Goodman diagram.

A very substantial amount of testing is required to obtain an $S-N$ curve for the simple case of fully reversed loading, and it will usually be impractical to determine whole families of curves for every combination of mean and alternating stress. There are a number of strategems for finessing this difficulty, one common one being the *Goodman diagram.* shown in Fig. 7. Here a graph is constructed with mean stress as the abscissa and alternating stress as the ordinate, and a straight "lifeline" is drawn from σ_e on the σ_{alt} axis to the ultimate tensile stress σ_f on the σ_m axis. Then for any given mean stress, the endurance limit — the value of alternating stress at which fatigue fracture never occurs — can be read directly as the ordinate of the lifeline at that value of σ_m. Alternatively, if the design application dictates a given ratio of σ_e to σ_{alt}, a line is drawn from the origin with a slope equal to that ratio. Its intersection with the lifeline then gives the effective endurance limit for that combination of σ_f and σ_m.

Miner's law for cumulative damage

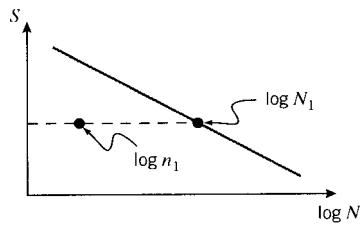

Figure 8: The concept of fractional lifetime.

When the cyclic load level varies during the fatigue process, a *cumulative damage* model is often hypothesized. To illustrate, take the lifetime to be N_1 cycles at a stress level σ_1 and N_2 at σ_2. If damage is assumed to accumulate at a constant rate during fatigue and a number of cycles n_1 is applied at stress σ_1, where $n_1 < N_1$ as shown in Fig. 8, then the fraction of lifetime consumed

will be n_1/N_1. To determine how many additional cycles the specimen will survive at stress σ_2, an additional fraction of life will be available such that the sum of the two fractions equals one:

$$\frac{n_1}{N_1} + \frac{n_2}{N_2} = 1$$

Note that absolute cycles and not log cycles are used here. Solving for the remaining cycles permissible at σ_2:

$$n_2 = N_2 \left(1 - \frac{n_1}{N_1}\right)$$

The generalization of this approach is called *Miner's Law,* and can be written

$$\boxed{\sum \frac{n_j}{N_j} = 1} \tag{1}$$

where n_j is the number of cycles applied at a load corresponding to a lifetime of N_j.

Example 1

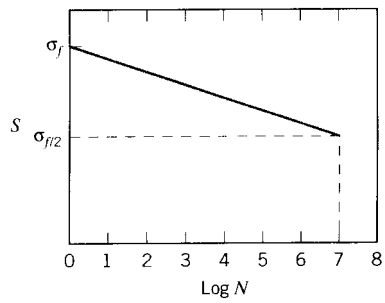

Figure 9: Linear S-N curve.

Consider a hypothetical material in which the S-N curve is linear from a value equal to the fracture stress σ_f at one cycle ($\log N = 0$), falling to a value of $\sigma_f/2$ at $\log N = 7$ as shown in Fig. 9. This behavior can be described by the relation

$$\log N = 14 \left(1 - \frac{S}{\sigma_f}\right)$$

The material has been subjected to $n_1 = 10^5$ load cycles at a level $S = 0.6\sigma_f$, and we wish to estimate how many cycles n_2 the material can now withstand if we raise the load to $S = 0.7\sigma_f$. From the S-N relationship, we know the lifetime at $S = 0.6\sigma_f =$ constant would be $N_1 = 3.98 \times 10^5$ and the lifetime at $S = 0.7\sigma_f =$ constant would be $N_2 = 1.58 \times 10^4$. Now applying Eqn. 1:

$$\frac{n_1}{N_1} + \frac{n_2}{N_2} = \frac{1 \times 10^5}{3.98 \times 10^5} + \frac{n_2}{1.58 \times 10^4} = 1$$

$$n_2 = 1.18 \times 10^4$$

Miner's "law" should be viewed like many other material "laws," a useful approximation, quite easy to apply, that *might* be accurate enough to use in design. But damage accumulation in fatigue is usually a complicated mixture of several different mechanisms, and the assumption of linear damage accumulation inherent in Miner's law should be viewed skeptically. If portions of the material's microstructure become unable to bear load as fatigue progresses, the stress must be carried by the surviving microstructural elements. The rate of damage accumulation in these elements then increases, so that the material suffers damage much more rapidly in the last portions of its fatigue lifetime. If on the other hand cyclic loads induce strengthening mechanisms such as molecular orientation or crack blunting, the rate of damage accumulation could drop during some part of the material's lifetime. Miner's law ignores such effects, and often fails to capture the essential physics of the fatigue process.

Crack growth rates

Certainly in aircraft, but also in other structures as well, it is vital that engineers be able to predict the rate of crack growth during load cycling, so that the part in question be replaced or repaired before the crack reaches a critical length. A great deal of experimental evidence supports the view that the crack growth rate can be correlated with the cyclic variation in the stress intensity factor[3]:

$$\boxed{\frac{da}{dN} = A\,\Delta K^m} \tag{2}$$

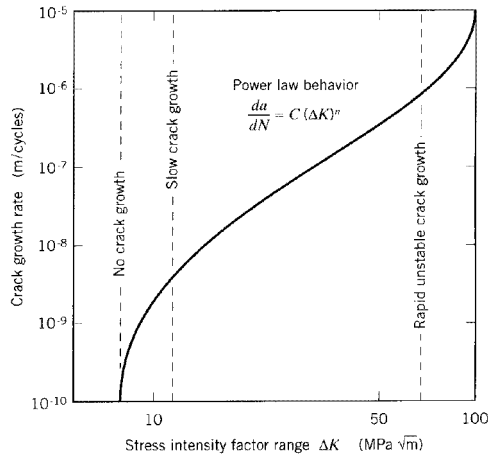

Figure 10: The Paris law for fatigue crack growth rates.

where da/dN is the fatigue crack growth rate per cycle, $\Delta K = K_{max} - K_{min}$ is the stress intensity factor range during the cycle, and A and m are parameters that depend the material, environment, frequency, temperature and stress ratio. This is sometimes known as the "Paris law," and leads to plots similar to that shown in Fig. 10.

[3]See Module 23.

The exponent m is often near 4 for metallic systems, which might be rationalized as the damage accumulation being related to the volume V_p of the plastic zone: since the volume V_p of the zone scales with r_p^2 and $r_p \propto K_I^2$, then $da/dn \propto \Delta K^4$. Some specific values of the constants m and A for various alloys in given in Table 1.

Table 1: Numerical parameters in the Paris equation.

alloy	m	A
Steel	3	10^{-11}
Aluminum	3	10^{-12}
Nickel	3.3	4×10^{-12}
Titanium	5	10^{-11}

Problems

1. A steel has an ultimate tensile strength of 110 kpsi and a fatigue endurance limit of 50 kpsi. The load is such that the alternating stress is 0.4 of the mean stress. Using the Goodman method with a safety factor of 1.5, find the magnitude of alternating stress that gives safe operation.

2. A titanium alloy has an ultimate tensile strength of 120 kpsi and a fatigue endurance limit of 60 kpsi. The alternating stress is 20 kpsi. Find the allowable mean stress, using a safety factor of 2.

3.

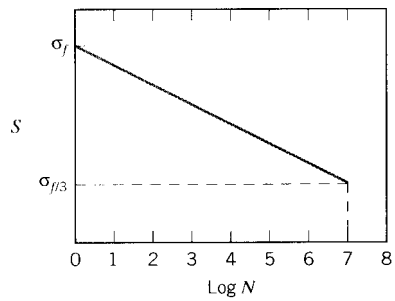

A material has an S-N curve that is linear from a value equal to the fracture stress σ_f at one cycle ($\log N = 0$), falling to a value of $\sigma_f/3$ at $\log N = 7$. The material has been subjected to $n_1 = 1000$ load cycles at a level $S = 0.7\sigma_f$. Estimate how many cycles n_2 the material can withstand if the stress amplitude is now raised to $S = 0.8\sigma_f$.

Prob. 3

4.

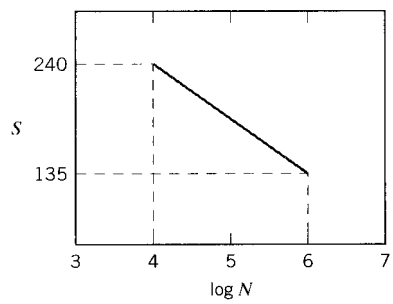

A steel alloy has an S-N curve that falls linearly from 240 kpsi at 10^4 cycles to 135 kpsi at 10^6 cycles. A specimen is loaded at 160 kpsi alternating stress for 10^5 cycles, after which the alternating stress is raised to 180 kpsi. How many additional cycles at this higher stress would the specimen be expected to survive?

Prob. 4

5. Consider a body, large enough to be considered infinite in lateral dimension, containing a central through-thickness crack initially of length $2a_0$ and subjected to a cyclic stress of amplitude $\Delta\sigma$. Using the Paris Law (Eqn. 2), show that the number of cycles N_f needed for the crack to grow to a length $2a_f$ is given by the relation

$$\ln\left(\frac{a_f}{a_0}\right) = A\,(\Delta\sigma)^2 \pi N_f$$

when $m = 2$, and for other values of m

$$\left|a_f^{1-m/2} - a_0^{1-m/2}\right| = \frac{2-m}{2m}\,A\,(\Delta\sigma)^m \pi^{m/2}\,N_f$$

6. Use the expression obtained in Prob. 5 to compute the number of cycles a steel component can sustain before failure, where the initial crack halflength is 0.1 mm and the critical crack halflength to cause fracture is 2.5 mm. The stress amplitude per cycle is 950 MPa. Take the crack to be that of a central crack in an infinite plate.

7. Use the expression developed in Prob. 5 to investigate whether it is better to limit the size a_0 of initial flaws or to extend the size a_f of the flaw at which fast fracture occurs. Limiting a_0 might be done with improved manufacturing or better inspection methods,

and increasing a_f could be done by selecting a material with greater fracture toughness. For the "baseline" case, take $m = 3.5, a_0 = 2$ mm, $a_f =$ mm. Compute the percentage increase in N_f by letting (a) the initial f aw size to be reduced to $a_0 = 1$ mm, and (b) increasing the final f aw size to $N_f = 10$ mm.

MIT OpenCourseWare
http://ocw.mit.edu

3.11 Mechanics of Materials
Fall 1999

For information about citing these materials or our Terms of Use, visit: http://ocw.mit.edu/terms.